Lesson 3 Changes to an equilibrium

Le Chatelier's principle states "***If a system at equilibrium is subjected to a change then the system will adjust to <u>partially</u> oppose the effect of the change"***

If a system at equilibrium is thrown momentarily out of equilibrium due to a change the system partially opposes the change by moving in a net backward or forward direction to re-establish equilibrium once more.

- Addition of product -> results in a net backward reaction.
- Addition of reactant -> results in a net forward reaction.
- An increase in concentration or pressure due to a decrease in volume -> results in a net movement in the direction which produces less particles.
  Eg $N_2(g) + 3H_2(g) \leftrightarrows 2NH_3(g)$ a net forward reaction will occur.
  Eg $H_2(g) + CO_2(g) \leftrightarrows H_2O(g) + CO(g)$ no net change because there are two particles on both sides, the system cannot respond.
- A decrease in concentration or pressure due to an increase in volume -> results in a net movement in the direction which produces more particles.
- An increase in pressure due to the addition of an inert gas -> no change.
- An increase in temperature -> net movement in the direction which will use energy.
  eg $N_2(g) + 3H_2(g) \leftrightarrows 2NH_3(g)$ $\Delta H$ = -ve an increase in temperature will result in a net backward reaction

  eg $H_2(g) + CO_2(g) \leftrightarrows H_2O(g) + CO(g)$ $\Delta H$ = +ve an increase in temperature will result in a net forward reaction
- A decrease in temperature -> net movement in the direction which will produce energy.
  eg $N_2(g) + 3H_2(g) \leftrightarrows 2NH_3(g)$ $\Delta H$ = -ve a decrease in temperature will result in a net forward reaction

  eg $H_2(g) + CO_2(g) \leftrightarrows H_2O(g) + CO(g)$ $\Delta H$ = +ve a decrease in temperature will result in a net backward reaction
- An increase in temperature -> net movement in the direction which will absorb energy.
  eg $N_2(g) + 3H_2(g) \leftrightarrows 2NH_3(g)$ $\Delta H$ = -ve a net backward reaction
  eg $H_2(g) + CO_2(g) \leftrightarrows H_2O(g) + CO(g)$ $\Delta H$ = +ve a net forward reaction

Addition of a catalyst -> no response to the equilibrium position of the system as the rate of the backward and forward reactions are effected equally. A catalyst only causes a reaction to reach equilibrium quicker than it would without a catalyst. Some reactions are so slow in reaching a dynamic equilibrium that it may take days.

***<u>It is important to note that the value of the equilibrium constant ($K_c$), which is the value of the reaction quotient ($Q_c$) when the reaction is at equilibrium, does not change unless there is a change in temperature.</u>***

For example take the following reaction. $3H_2(g) + N_2(g) \leftrightarrows 2NH_3(g)$

$$\frac{[NH_3]^2}{[H_2]^3\,[N_2]}$$

It's reaction quotient is shown on the right. When the reaction, at equilibrium, is disturbed by the addition of, say, $H_2$ gas the value of the reaction quotient decreases and the reaction responds in a way as to restore its value back to $K_c$.

****** Remember $K_c$ is the value of the reaction quotient ($Q_c$) at equilibrium and this does not change when the reaction is at equilibrium at a given temperature.***

Consider a mixture of $H_2$ and $N_2$ which was placed in a sealed container and allowed to reach equilibrium. The reaction took place according to the equation below.

$$N_2(g) + 3H_2(g) \leftrightarrows 2NH_3(g) \quad \Delta H = -ve$$

Fill in the blank boxes.

| Change | Final change when it returns to equilibrium | What the graph looks like | Value of $K_c$ | Response |
|---|---|---|---|---|
| Addition of reactant, $N_2$ gas | $[N_2]$ = ↑ $[H_2]$= ↓ $[NH_3]$ = ↑ | 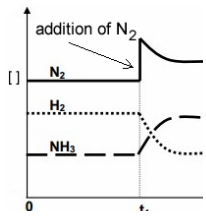 | No change | Net forward reaction |
| Increase the pressure by a volume decrease | $[N_2]$ = ↑ $[H_2]$= ↑ $[NH_3]$ = ↑ | 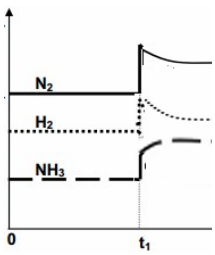 | No change | Net forward reaction |
| Removal of product, $NH_3$ gas | $[N_2]$ = ↓ $[H_2]$= ↓ $[NH_3]$ = ↓ | 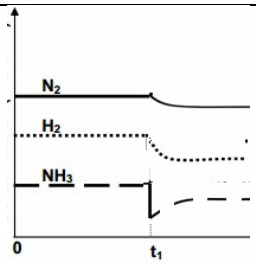 | No change | Net for forward reaction |
| Catalyst added to the equilibrium mixture | No change | 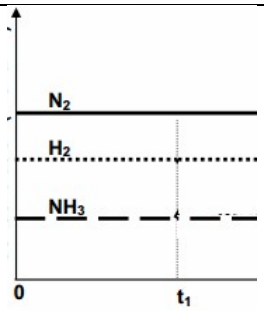 | No change | Effects backward and forward rates equally |

| | | | | |
|---|---|---|---|---|
| Temperature decrease | $[N_2]$ = ↓ $[H_2]$= ↓ $[NH_3]$ = ↑ | 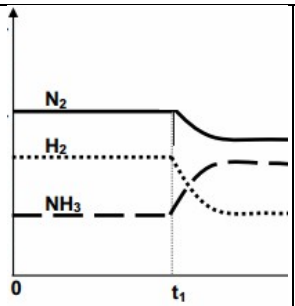 | increase | Net forward reaction |
| Temperature increase | $[N_2]$ = $[H_2]$= $[NH_3]$ = | 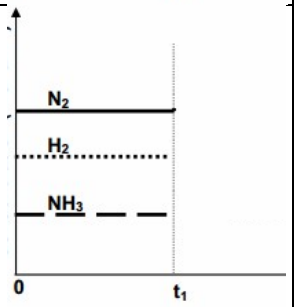 | | |
| Removal of product ($NH_3$ gas) | $[N_2]$ = $[H_2]$= $[NH_3]$ = | 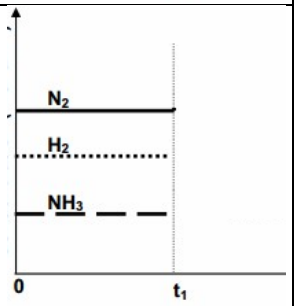 | | |
| Increase in pressure by the addition of helium gas | No change | 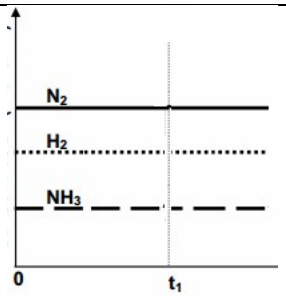 | No change | No change. *In order to shift the equilibrium position increase in pressure must result from a change in volume.* |

1)

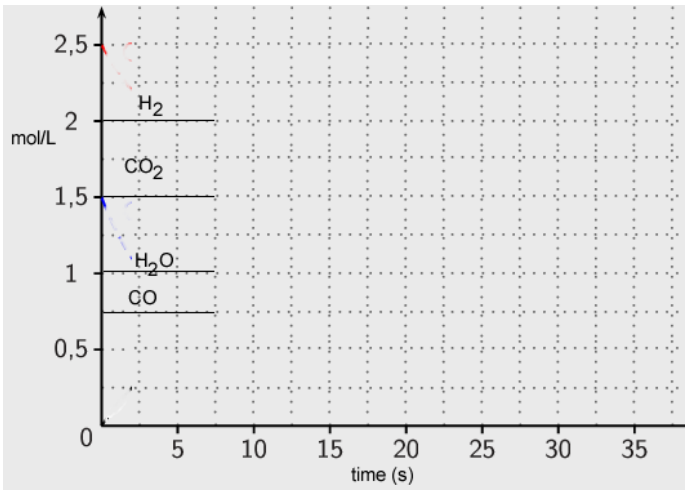

Consider a sealed container with a gaseous mixture of $H_2O$ and $CO_2$ . This mixture was allowed to react and reach equilibrium according to the equation below.
$H_2(g) + CO_2(g) \leftrightarrows H_2O(g) + CO(g)$ $\Delta H = +42 kJ\ mol^{-}$. Show on the graph below how the system responds to the following changes. If the system responds equilibrium is established within 5 seconds of the change.
   a) $CO_2$ gas is added at 7.5 s
   b) Helium gas is added at 15 s
   c) Temperature is increased at 25s
   d) Volume is doubled at 30 s
   e) Calculate $K_c$ at 5s

2)

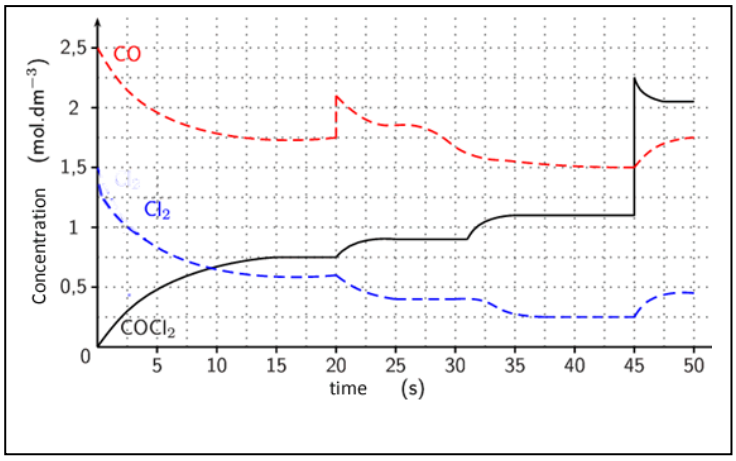

Consider the reaction

$CO(g) + Cl_2(g) \leftrightarrows COCl_2(g)$ $\Delta H = -108 kJ/mol$

Indicate what happens at

20s

30s

45s

3)

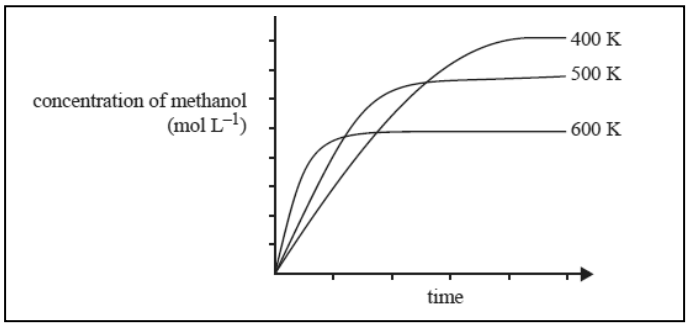

Methanol is produced on an industrial scale by the catalytic conversion of a mixture of hydrogen and carbon monoxide gases at a temperature of 520 K and a pressure of 50 to 100 atmospheres. The reaction that occurs in the methanol converter is

$CO(g) + 2H_2(g) \leftrightarrows CH_3OH(g)$

Carbon monoxide gas and hydrogen gas are mixed in a reaction vessel and equilibrium is established. The graph on the right shows how the concentration of methanol in this vessel changes with time at three different temperatures. The pressure is the same at each temperature.

i) Is the reaction exothermic or endothermic? Explain

ii) Explain why a moderately high temperature of 520 K is used although the equilibrium concentration of methanol is greater at lower temperatures.

iii) Explain why, at a given temperature, the use of high pressures results in a greater equilibrium concentration of methanol.

iv) A catalyst consisting of a mixture of copper, zinc and aluminium is used to increase the rate of this reaction. Explain how a catalyst can increase reaction rate.

4)

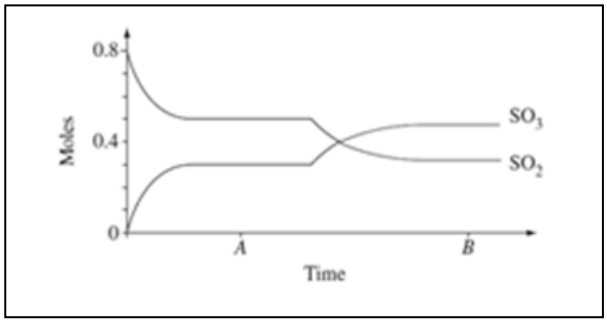

At room temperature an unknown amount of mols of $SO_2$ and 0.40 moles of $O_2$ were introduced into a sealed 10.00 L vessel and allowed to come to equilibrium.

The moles of $SO_3$ and $SO_2$ present in the reaction vessel over time is shown on the right.

a) Write the expression for $K_c$ and calculate the value for the equilibrium constant at time A.

b) Explain why a new equilibrium position was established at time B.